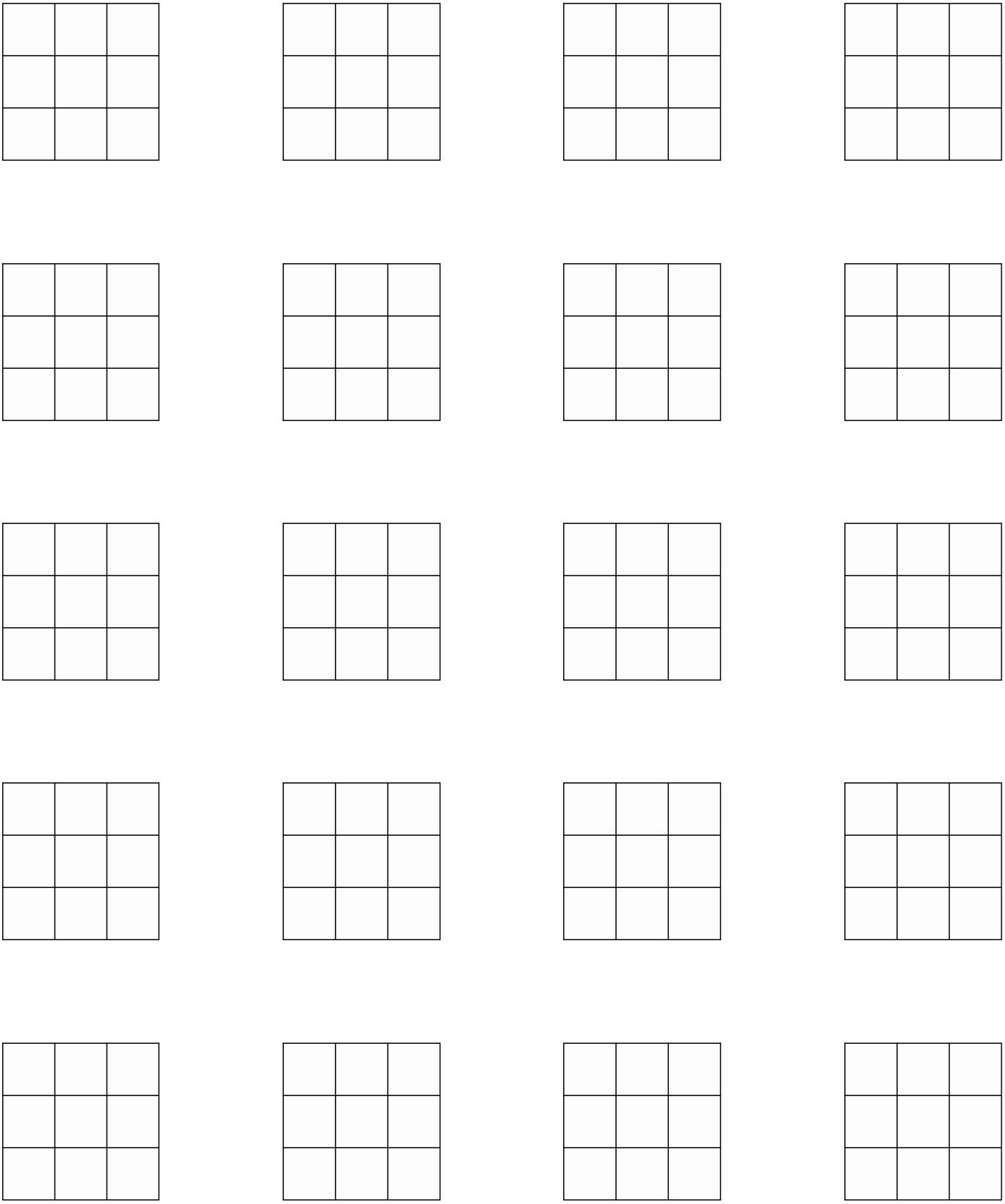

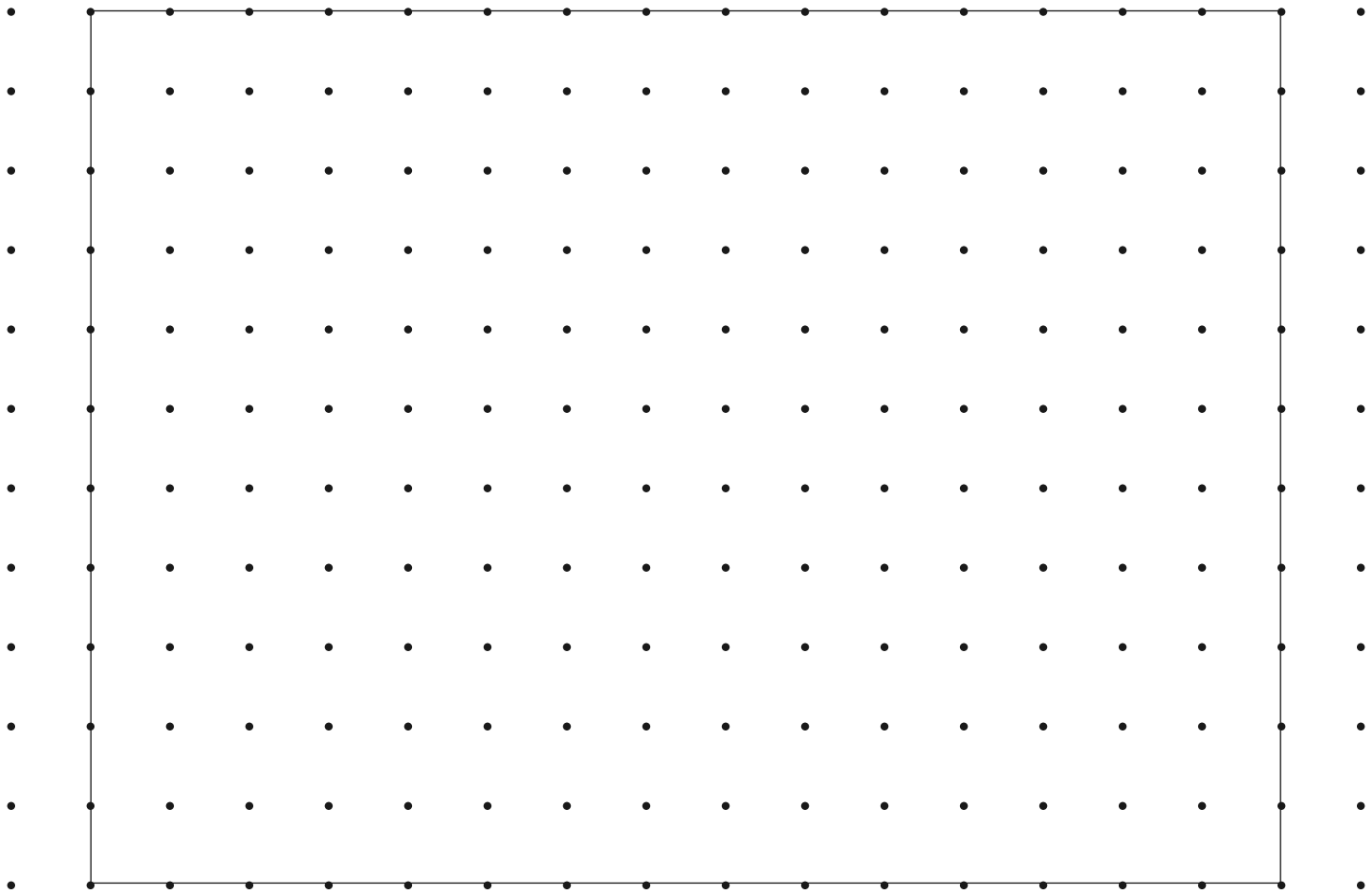

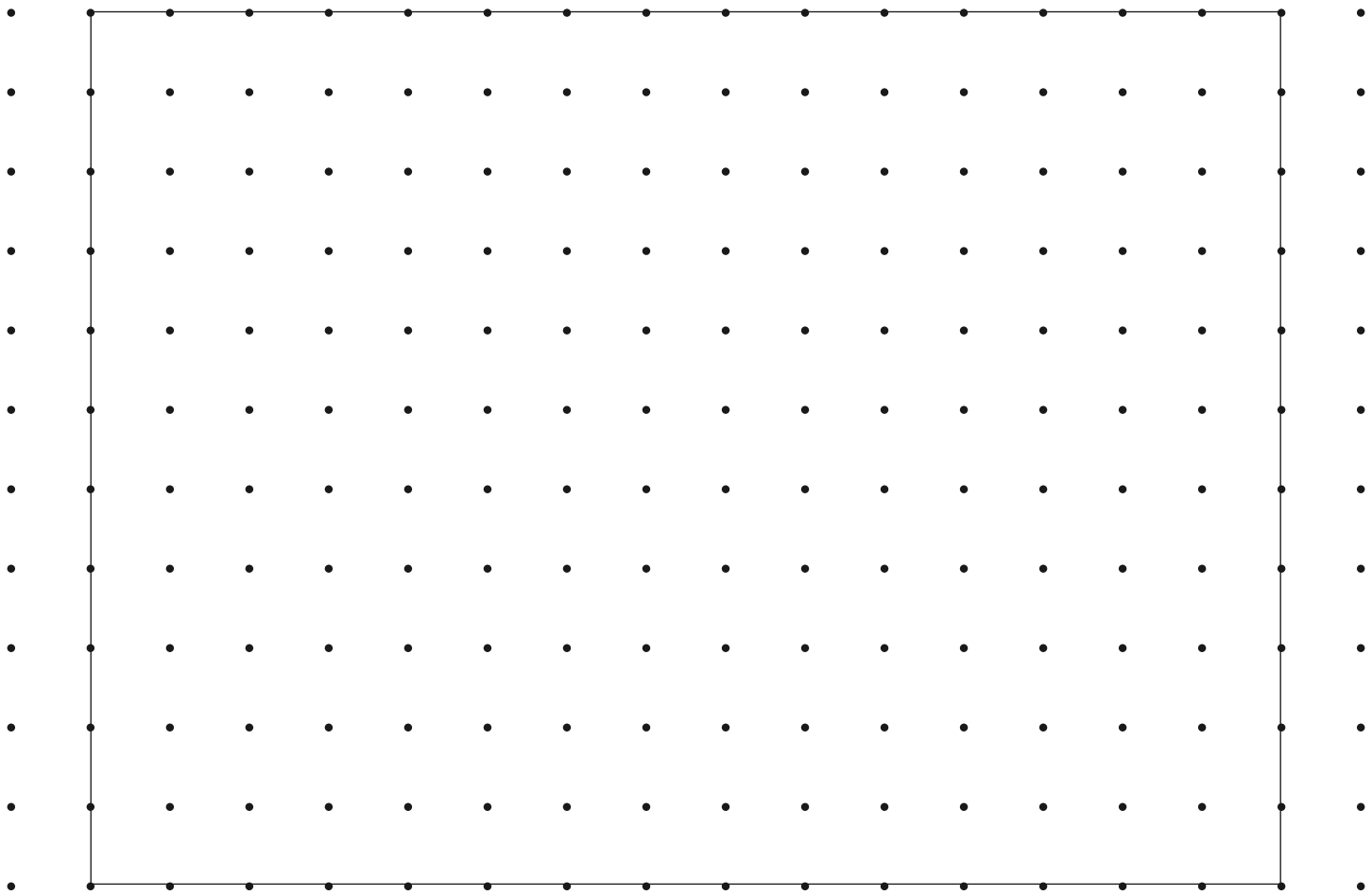

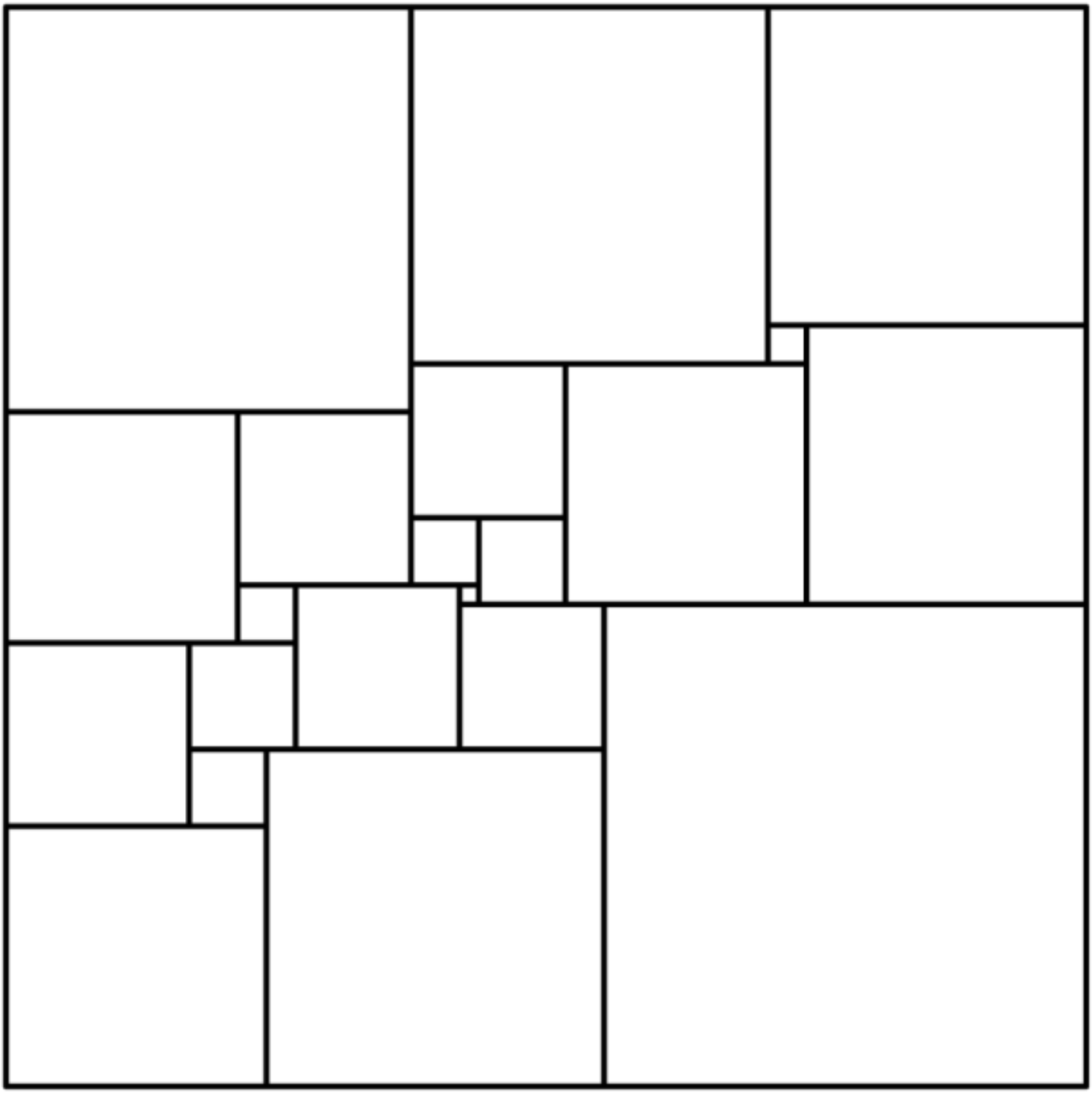

16		2	
3	14		
5			12
	6		8

16		2	
3	14		
5			12
	6		8

16		2	
3	14		
5			12
	6		8

16		2	
3	14		
5			12
	6		8

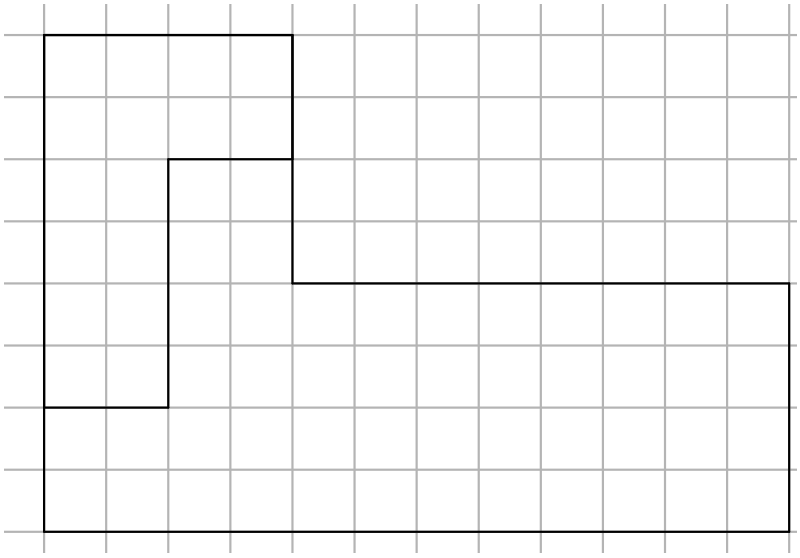

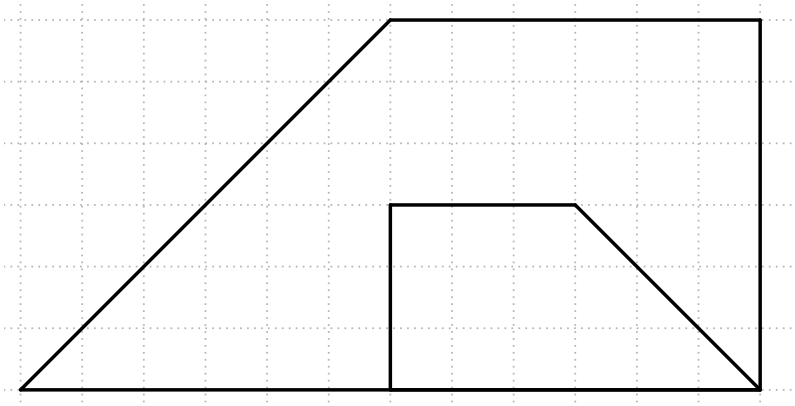

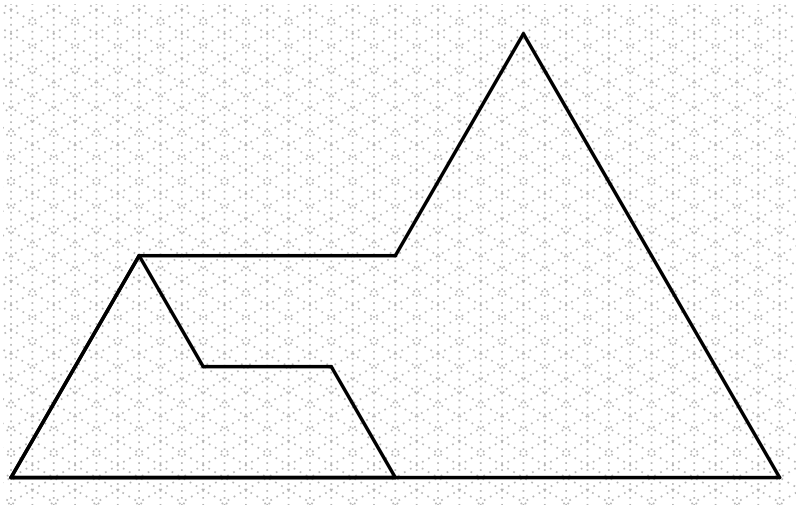

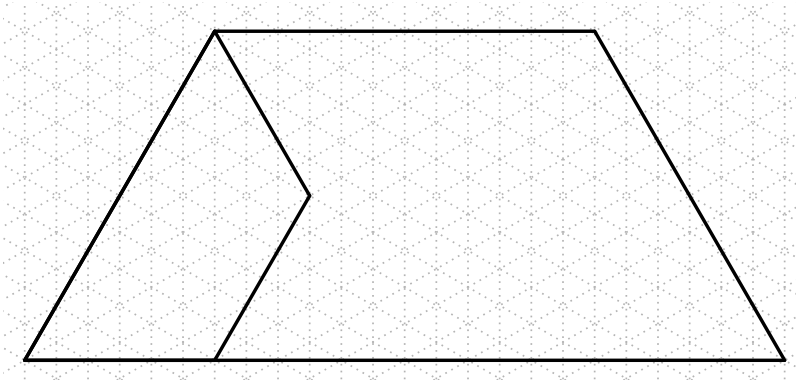

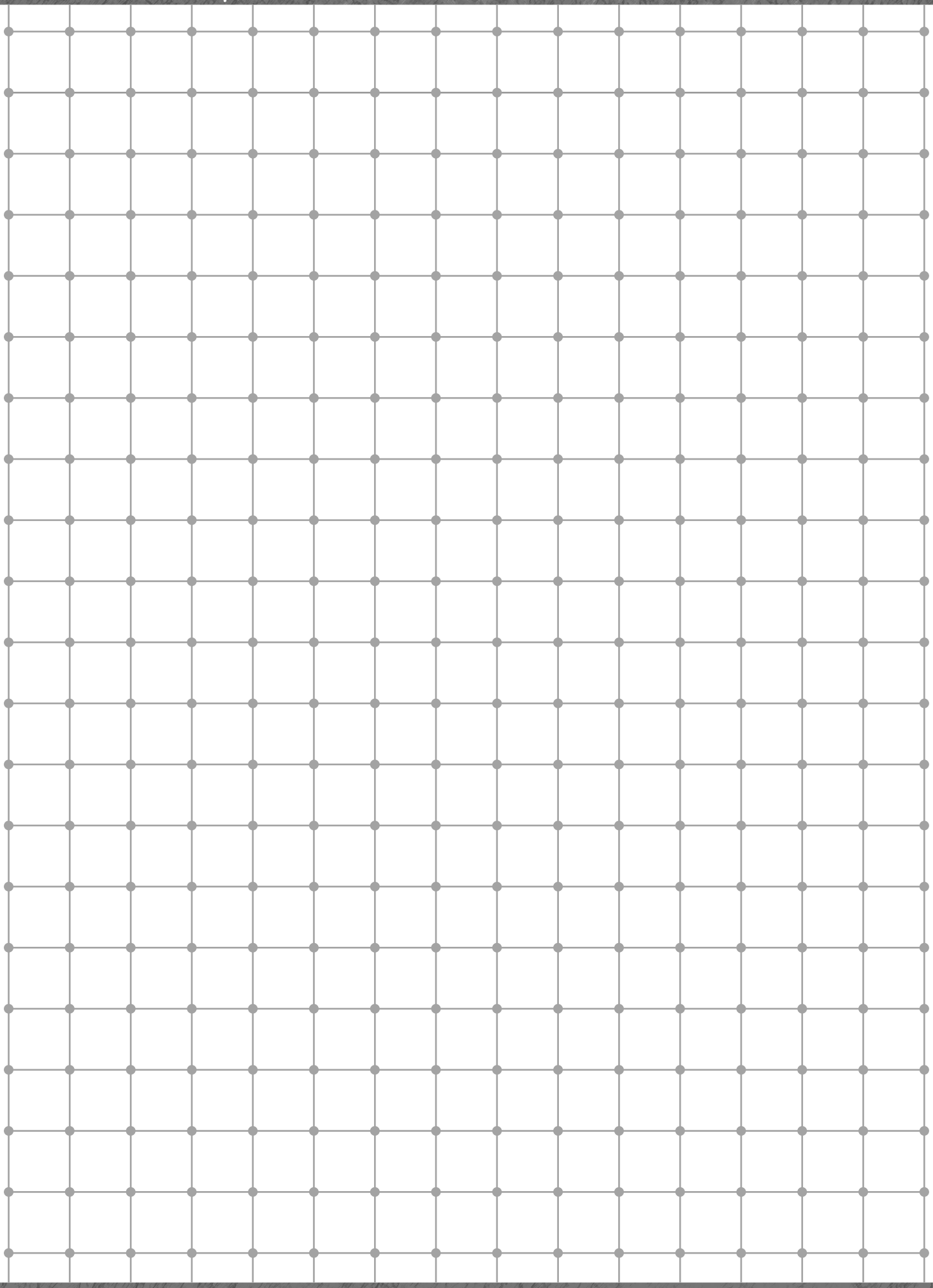

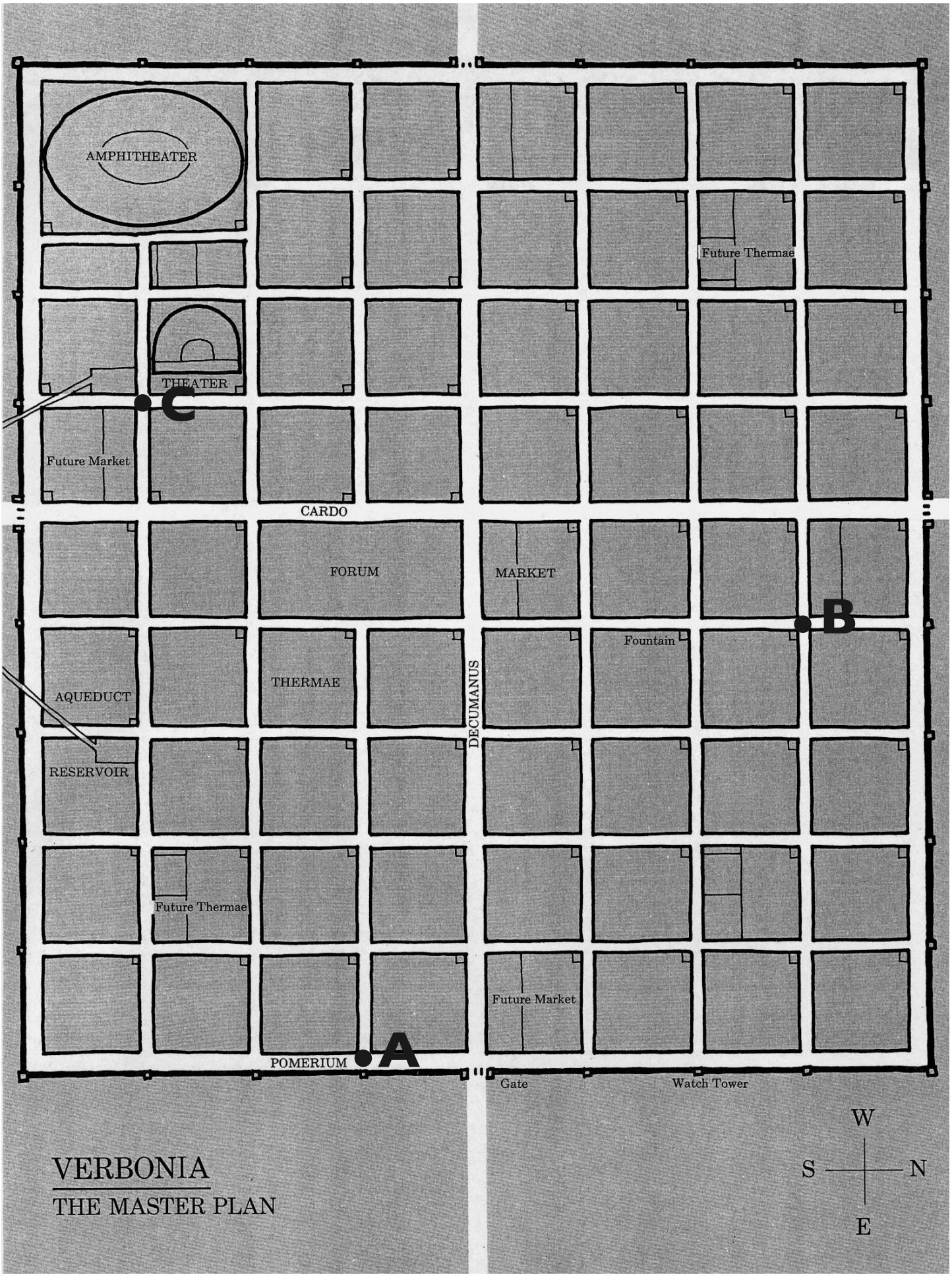
AMPHITHEATER
Future Thermae
THEATER
C
Future Market
CARDO
FORUM
MARKET
B
Fountain
AQUEDUCT
THERMAE
DECUMANUS
RESERVOIR
Future Thermae
Future Market
POMERIUM
A
Gate
Watch Tower
VERBONIA

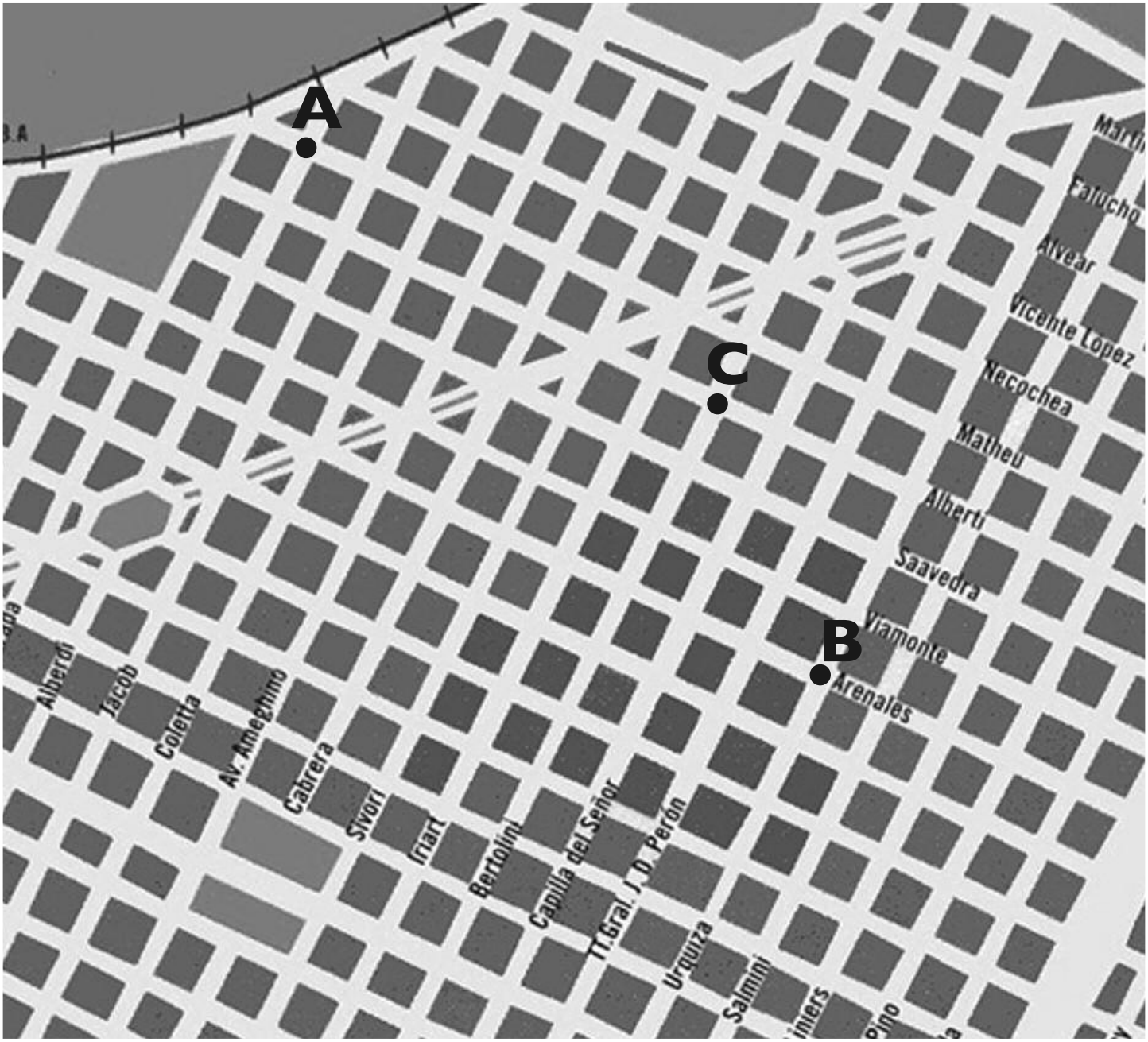

THE MASTER PLAN
W
S
N
E

A
B
C
Alvear
Vicente López
Necochea
Matheu
Alberti
Saavedra
Viamonte
Arenales
Alberdi
Jacob
Colerta
Av. Amegnino
Cabrera
Sivori
Iriart
Bertolini
Capilla del Señor
Tf.Gral. J. D. Perón
Urquiza
Salmini

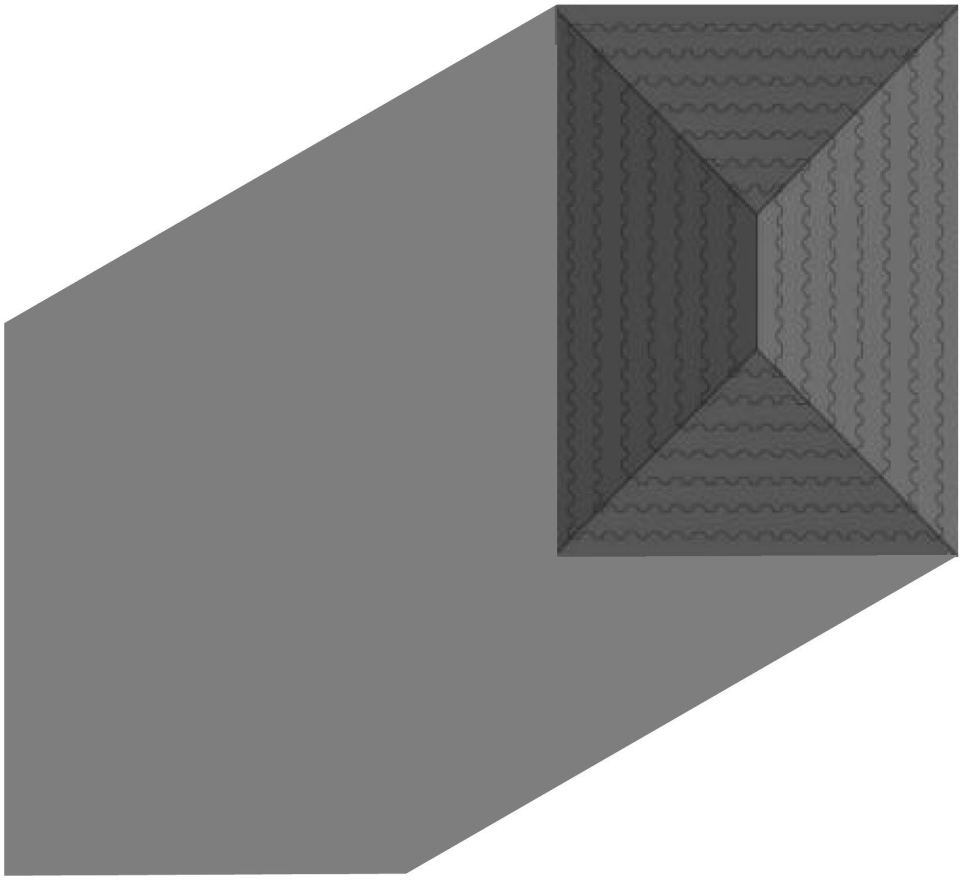

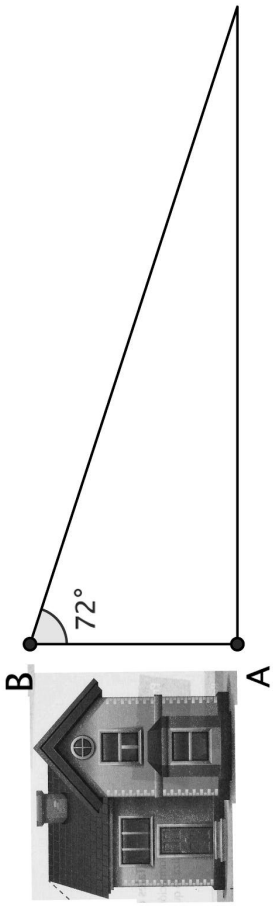

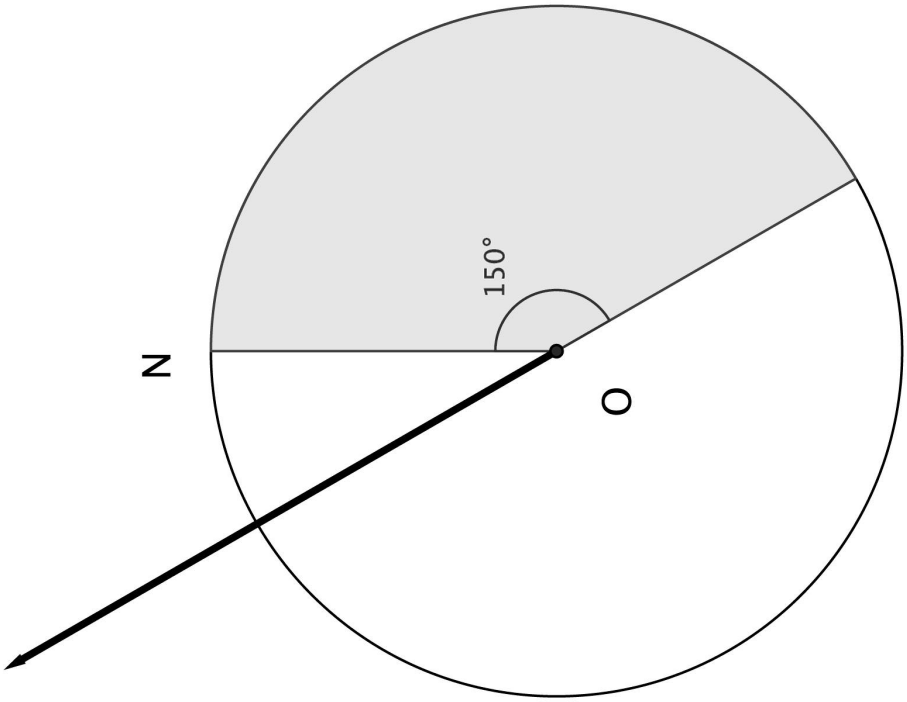

B
A
72°

N
O
150°

Mensaje original

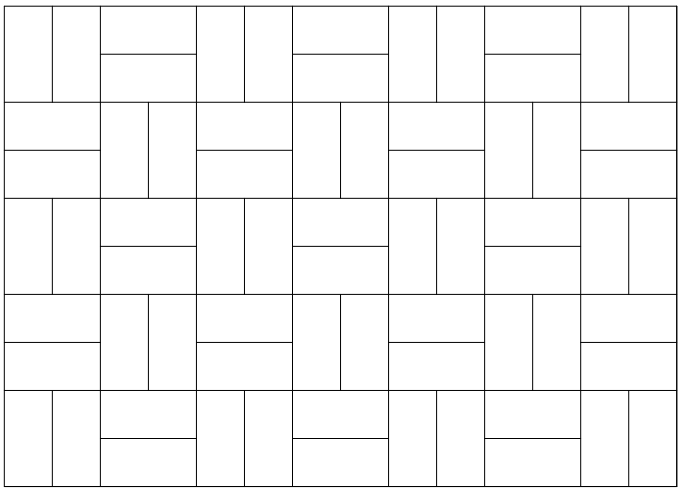

Mensaje codificado

Mensaje transmitido

Mensaje codificado

Mensaje desenmascarado

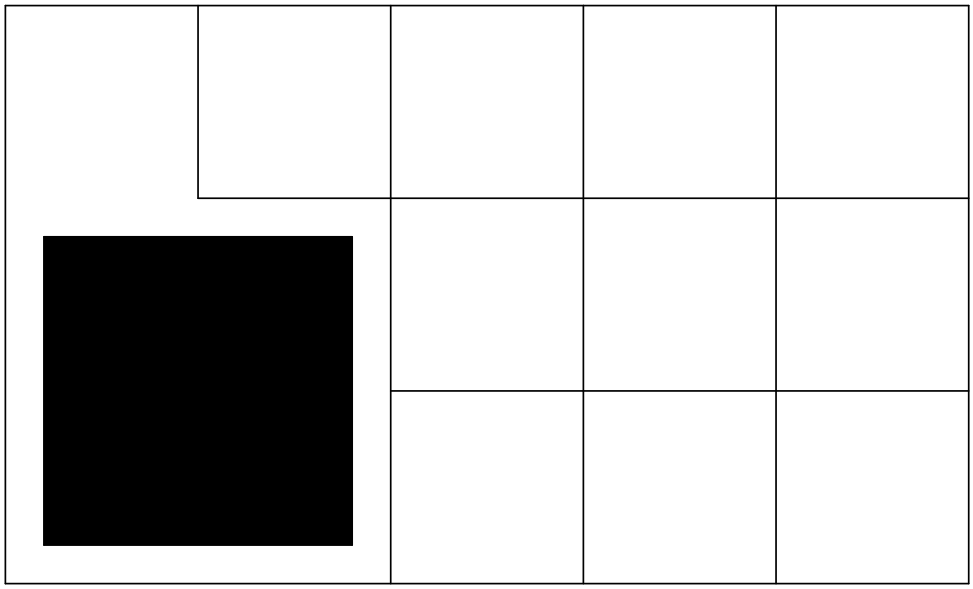

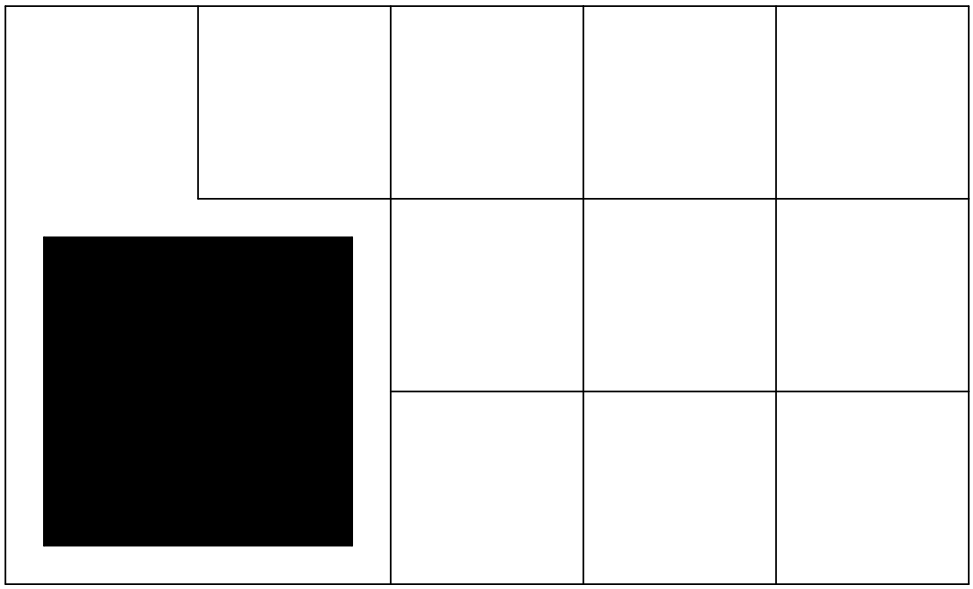

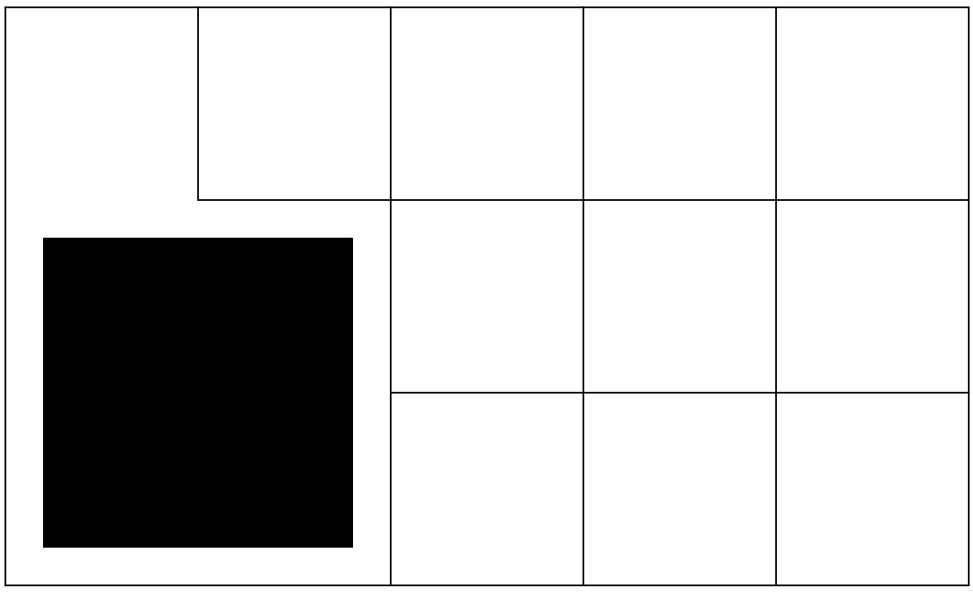

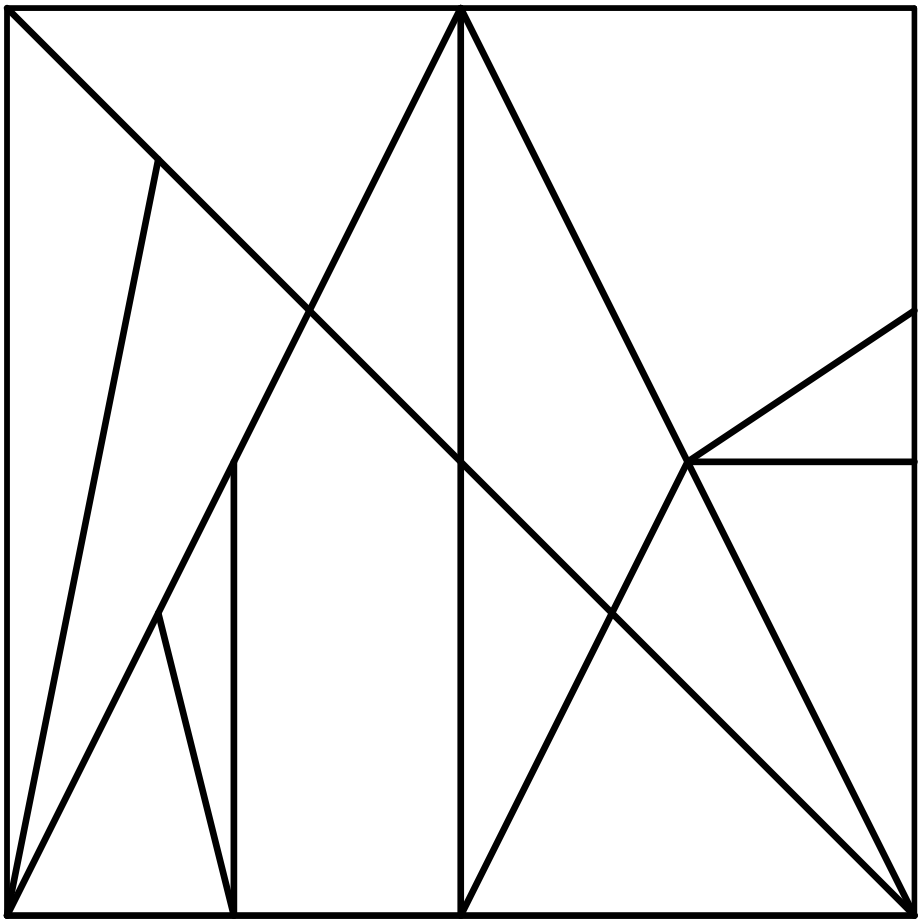

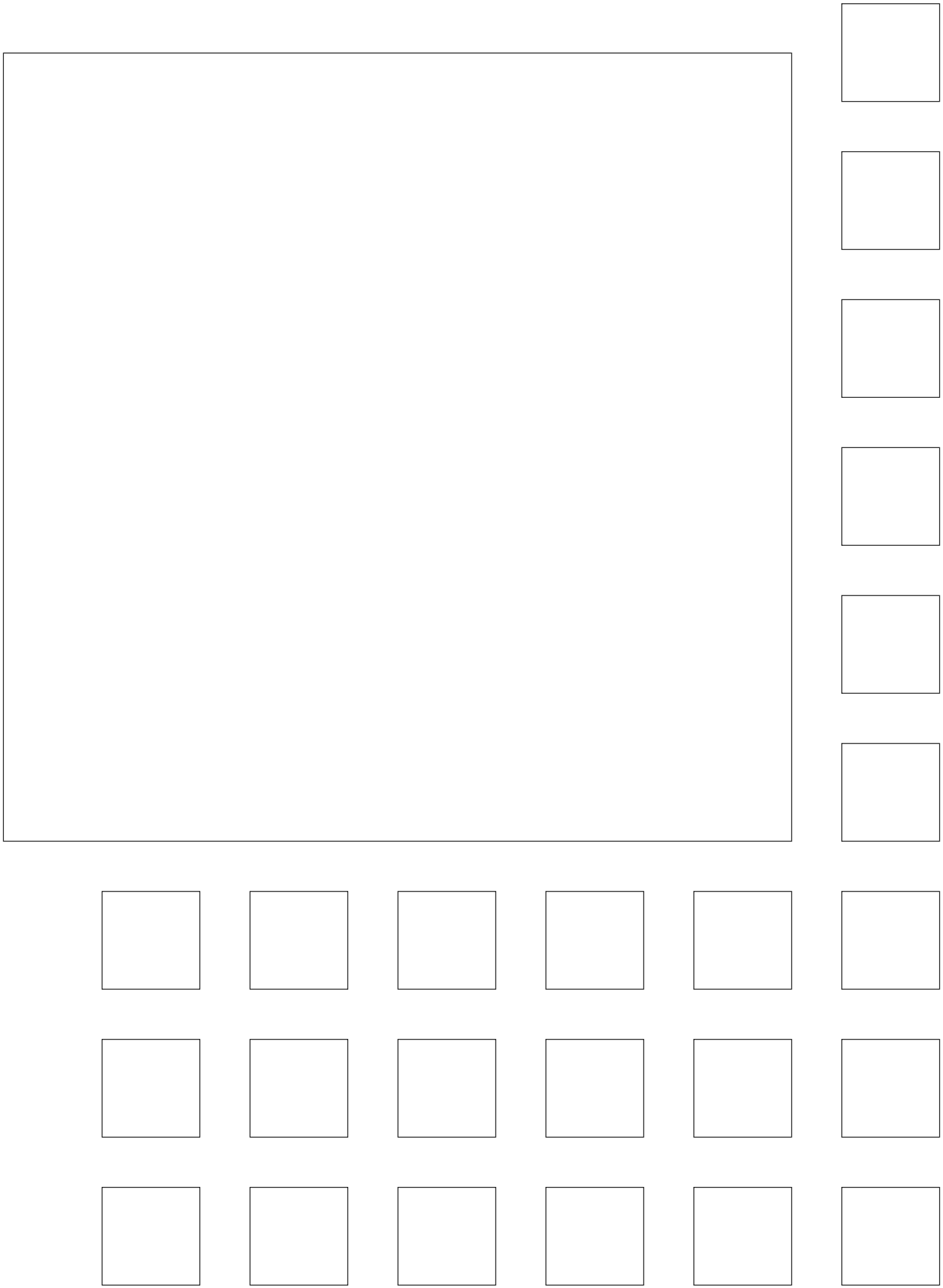

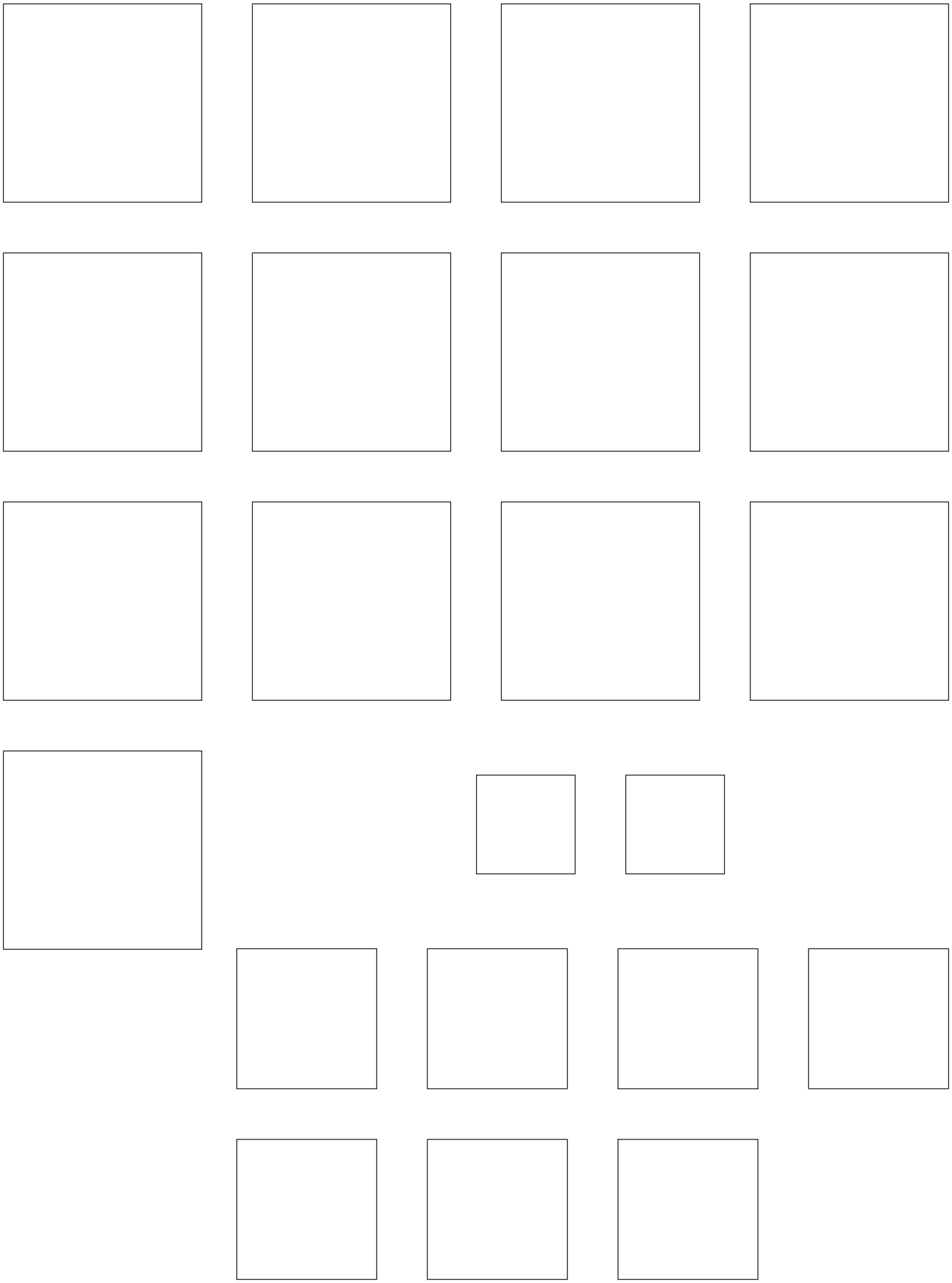

1	48	31	50	33	16		18
30		46	3		19	14	35
47	2	49	32	15	34	17	
	29	4	45	20		36	13
5	44	25		9	40	21	
28		8	41	24		12	37
43	6		26	39	10		22
	27	42	7		23	38	11

1	48	31	50	33	16		18
30		46	3		19	14	35
47	2	49	32	15	34	17	
	29	4	45	20		36	13
5	44	25		9	40	21	
28		8	41	24		12	37
43	6		26	39	10		22
	27	42	7		23	38	11

1	48	31	50	33	16		18
30		46	3		19	14	35
47	2	49	32	15	34	17	
	29	4	45	20		36	13
5	44	25		9	40	21	
28		8	41	24		12	37
43	6		26	39	10		22
	27	42	7		23	38	11

— Los ordenadores han facilitado los cálculos en los procesos iterativos. ¿Sabrías explicar qué es un proceso iterativo? ¿En qué cartel o carteles se habla de estos procesos? Cítalos.

— El ajedrez y los cuadrados mágicos comparten algunos aspectos en común. Por ejemplo su aparición se produce en Asia. ¿Qué matemáticos se nombran en esos lugares?

— Un importante científico y político estadounidense inventó un cuadrado mágico del tamaño de un tablero de ajedrez. ¿Cuál era su nombre?

— ¿Cómo se llama el método de escritura que consiste en escribir una línea de izquierda a derecha y la siguiente de derecha a izquierda, y así sucesivamente.

— La cuadratura del círculo es uno de los problemas más famosos de la Grecia Clásica. ¿En qué consiste? ¿En qué año se demostró que no tiene solución?

— Nombra tres matemáticos griegos indicando el motivo por el que aparecen en esta exposición.

— Aunque parezca un puzle como el tangram, es el precursor de una moderna rama de las matemáticas que ayuda a contar. ¿Cómo se llama?

— En el Congreso de Matemáticos celebrado en París en 1900 se pronunció una conferencia que marcó líneas de investigación para el siglo XX. ¿Quién fue el ponente? ¿Qué estableció en esa conferencia?

— ¿En qué época se producen cambios importantes en la notación matemática, como usar letras en lugar de números, signos para las operaciones aritméticas, etc.? ¿Qué matemáticos contribuyeron a ello?

— En la exposición se nombran dos Leonardo. ¿Quiénes son? Cita alguna de sus aportaciones.

— El desplazamiento por retículas o cuadrículas inspiró la aparición de una nueva forma de medir distancia. ¿Cuál?

— La idea de unir geometría y álgebra dio lugar a la geometría analítica. ¿Qué dos matemáticos la impulsaron?

— ¿Cómo se llama el espacio que se crea al cortar la esquina de un edificio? ¿Qué beneficios aporta a los peatones y a los vehículos?

— En matemáticas se usa tanto la letra x que incluso se ha colado una donde no le tocaba estar. ¿Te animas a encontrarla?